Last time in Phys 157...

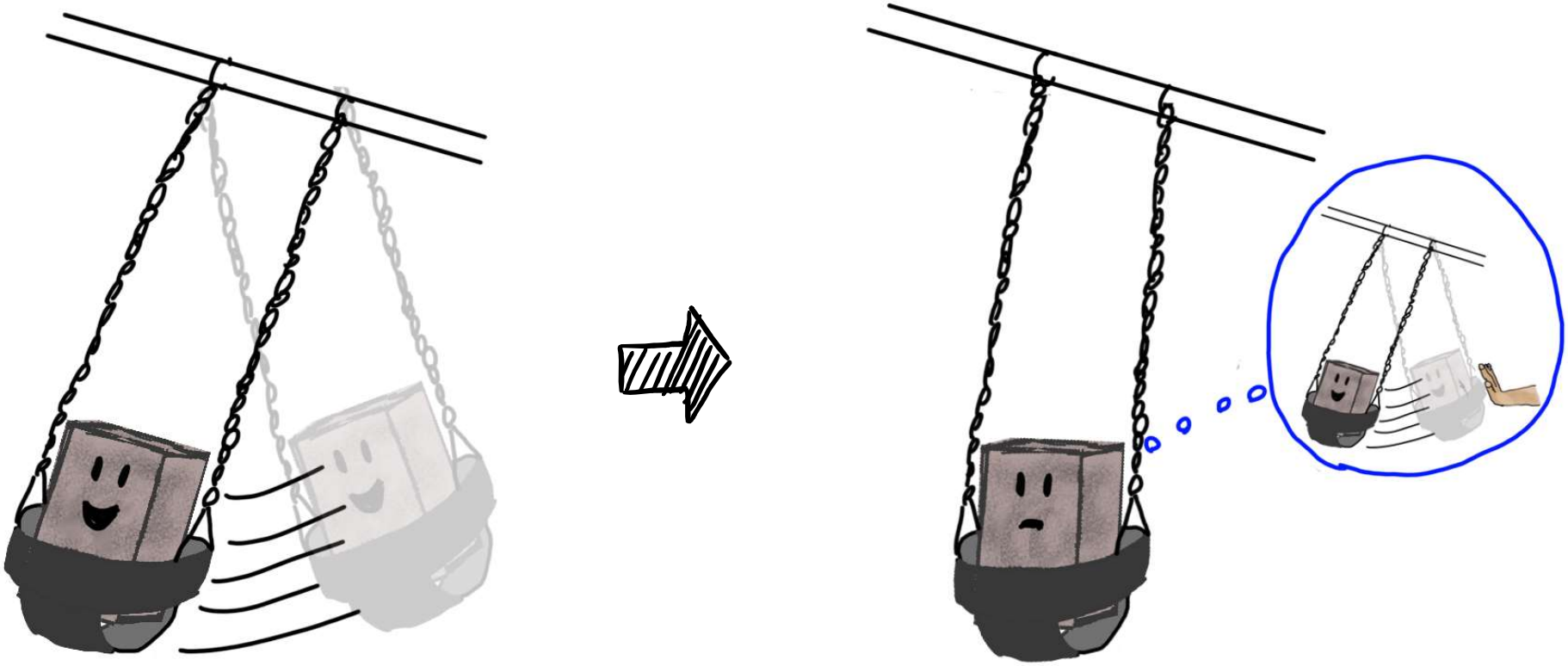

Exponential decay:

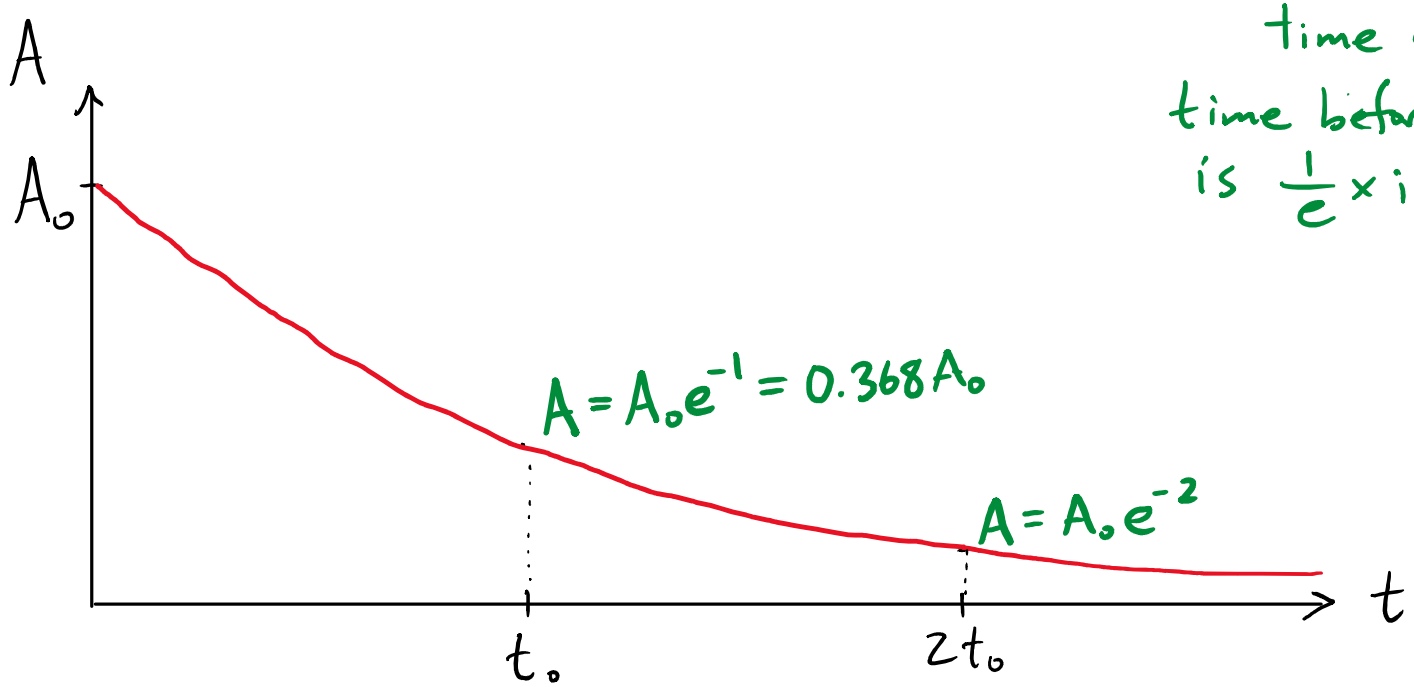

- when amplitude/energy decreases by fixed fraction each period

$$\boxed{A = A_0 e^{-t/t_0}}$$

time constant = time before amplitude is $\frac{1}{e} \times$ initial amplitude

Damped oscillations

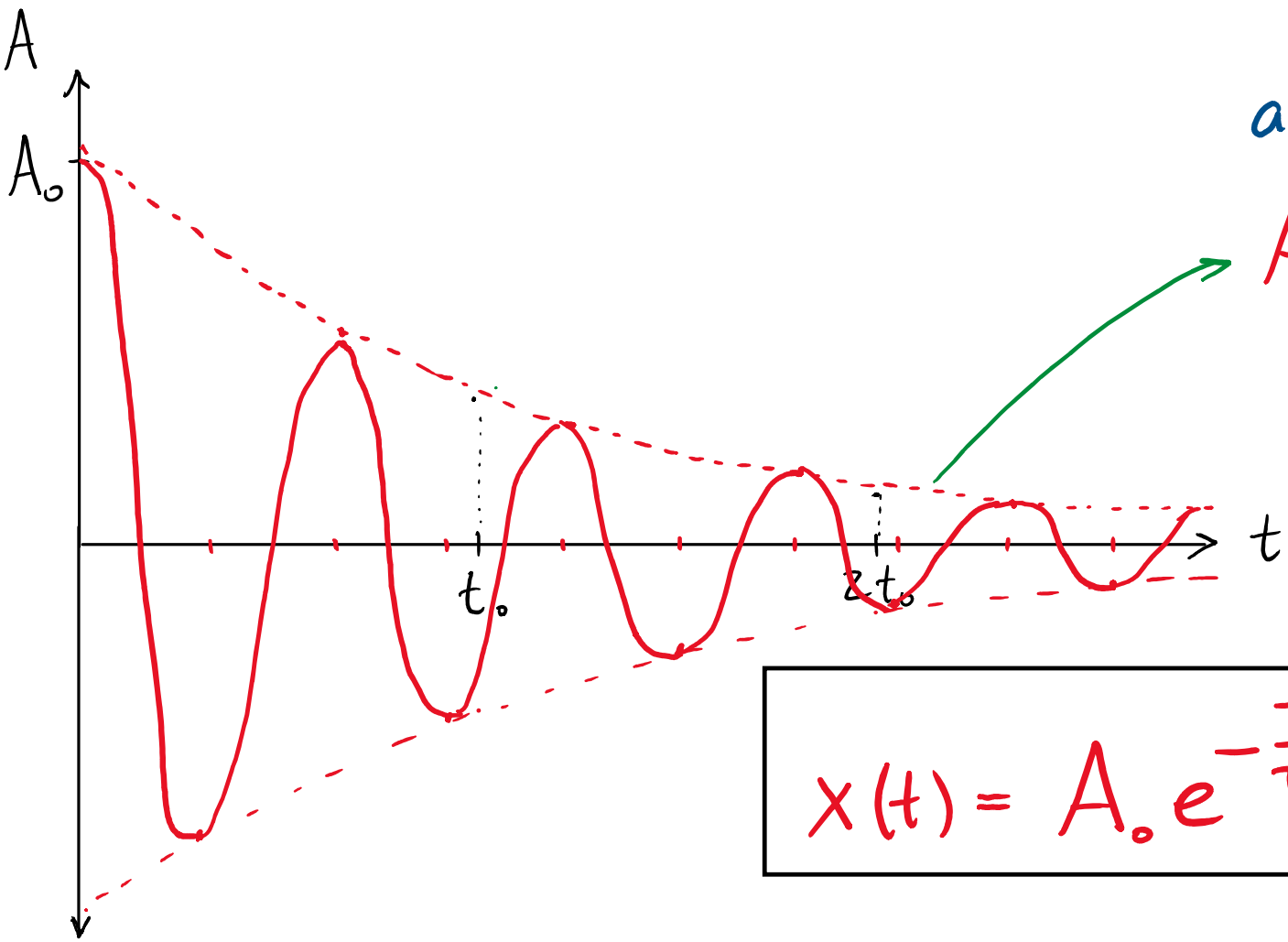

amplitude:

$$A = A_0 e^{-\frac{t}{t_0}}$$

multiplies cosine

$$\boxed{x(t) = A_0 e^{-\frac{t}{t_0}} \cos(\omega t + \phi)}$$

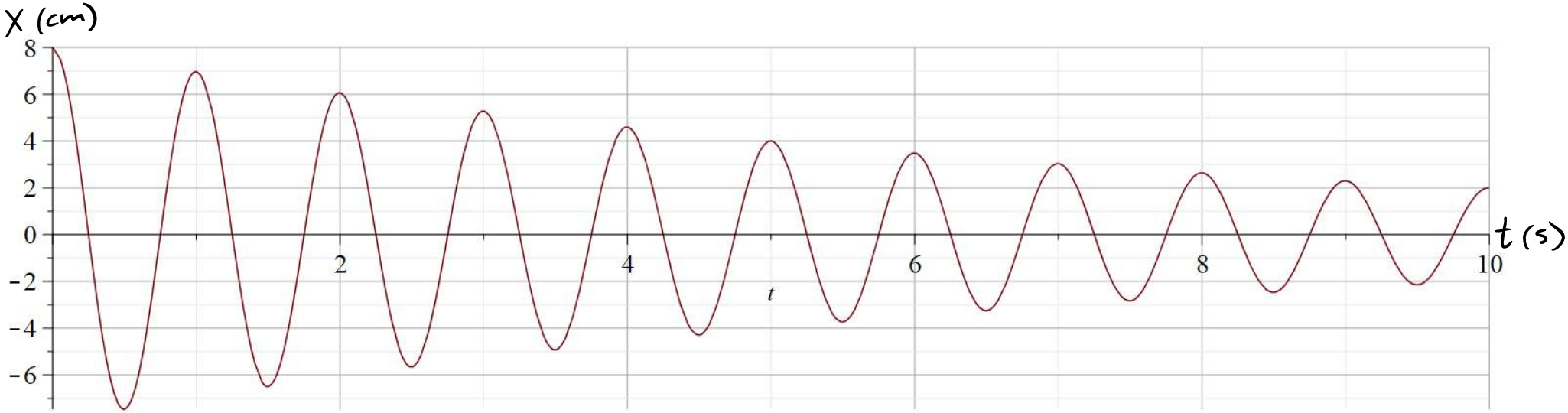

The graph shows displacement vs time for a damped oscillation. The time constant t_0 in this case is nearest to

A) 1s B) 3s C) 5s D) 7s E)9s

EXTRA: Can you find t_0 exactly?

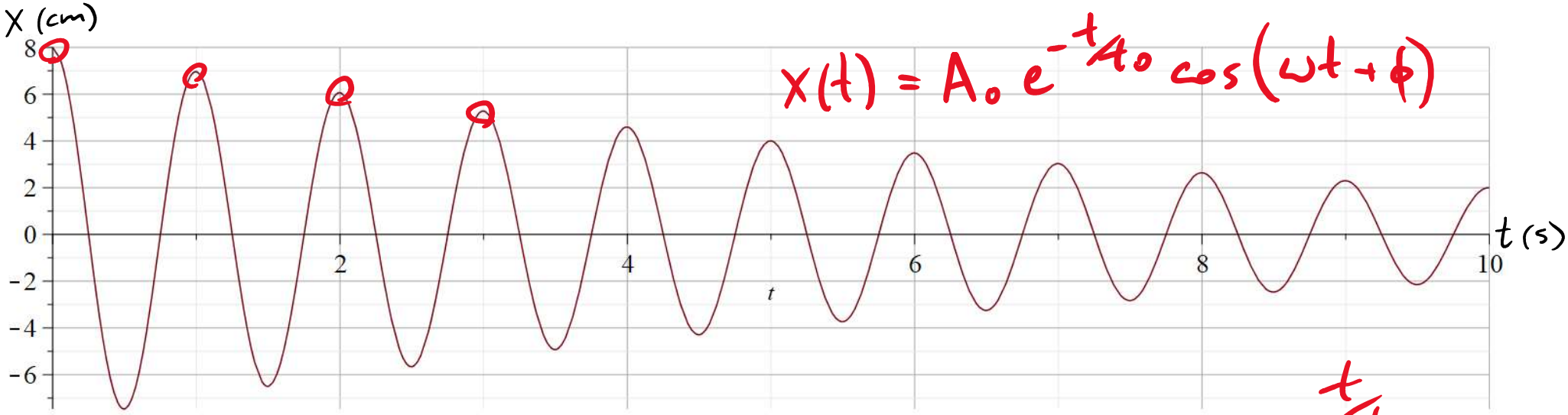

$x(t) = A_0 e^{-t/t_0} \cos(\omega t + \phi)$

At circled points, $\cos = 1$ so $x(t) = A_0 e^{-t/t_0}$

The graph shows displacement vs time for a damped oscillation. The time constant t_0 in this case is nearest to

At $t=0$, $x = 8$cm. At $t = 2$s, $x = 6$cm.

A) 1s B) 3s C) 5s D) 7s E)9s

$6\text{cm} = 8\text{cm} \times e^{-\frac{(2s)}{t_0}}$

$\Rightarrow e^{-2s/t_0} = 0.75$

$\Rightarrow -\frac{2s}{t_0} = \ln(0.75)$

$\Rightarrow t_0 \approx 7s$

EXTRA: Can you find t_0 exactly?

Forces that lead to damping are velocity dependent & opposite direction to velocity.

examples:

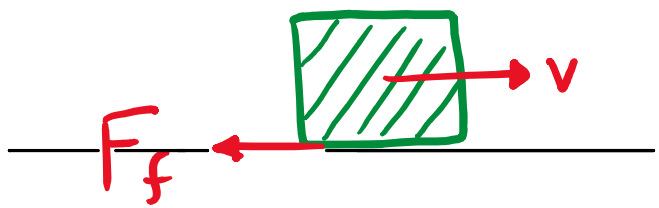

friction

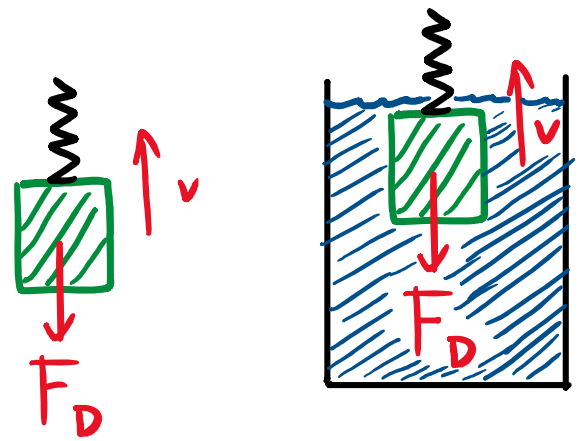

drag forces in air or fluids

Example: drag forces from air/fluids

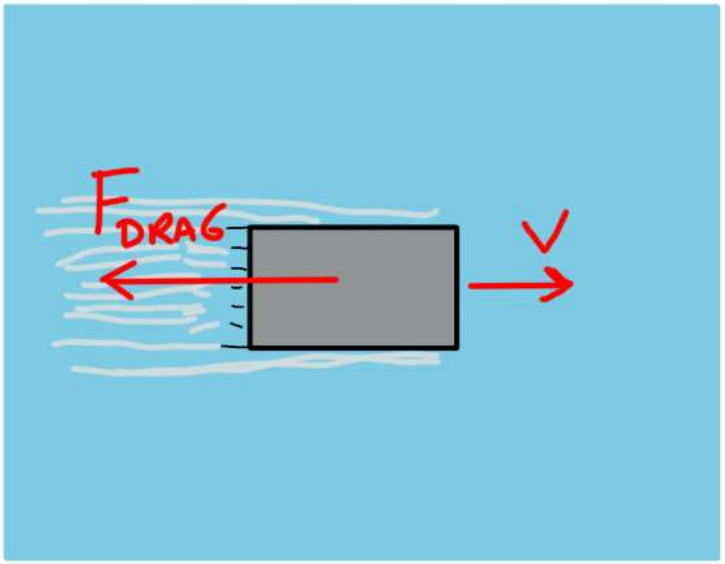

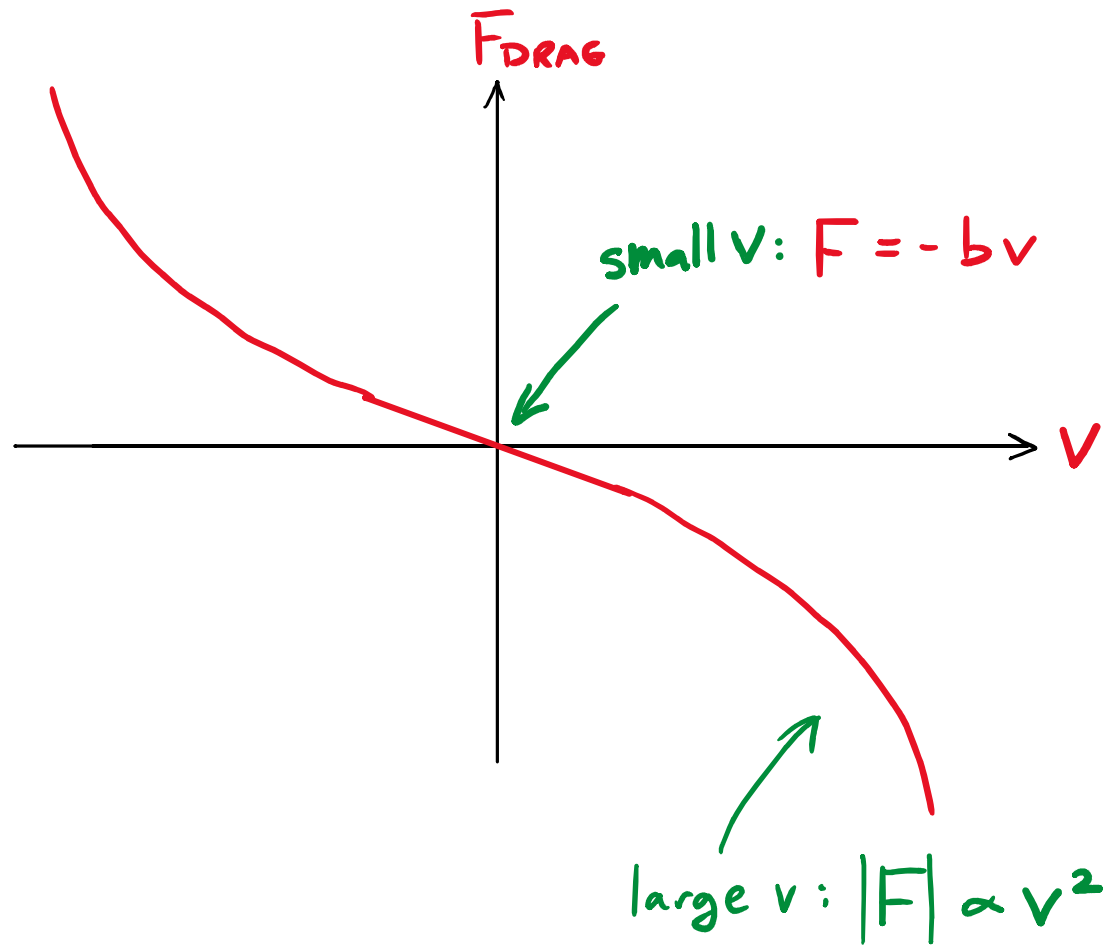

Example: viscous fluid drag

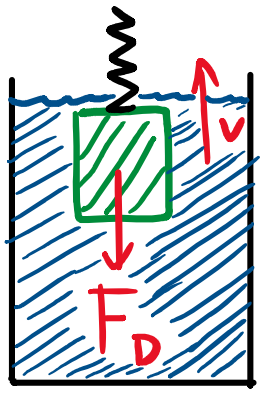

damping constant

$$F_D = -bv$$

$$F_{NET} = -kx - bv$$

Equations of motion:

$$\frac{dx}{dt} = v$$

$$\frac{dv}{dt} = -\frac{k}{m}x - \frac{b}{m}v$$

This is $a = \frac{F}{m}$

use these to predict how x and v change with time

$$\frac{dx}{dt} = v \qquad \frac{dv}{dt} = -\frac{k}{m}x - \frac{b}{m}v$$

Solution is:

$$x(t) = A_0 e^{-\frac{t}{t_0}} \cos(\omega t + \phi)$$

check: calculate $v = \frac{dx}{dt}$ and then verify 2nd eqn.

$$t_0 = \frac{2m}{b} \qquad \omega = \sqrt{\frac{k}{m} - \frac{b^2}{4m^2}}$$

valid for $b < 2\sqrt{km}$

Simulation or demo of damped oscillation

no damping (idealized situation)

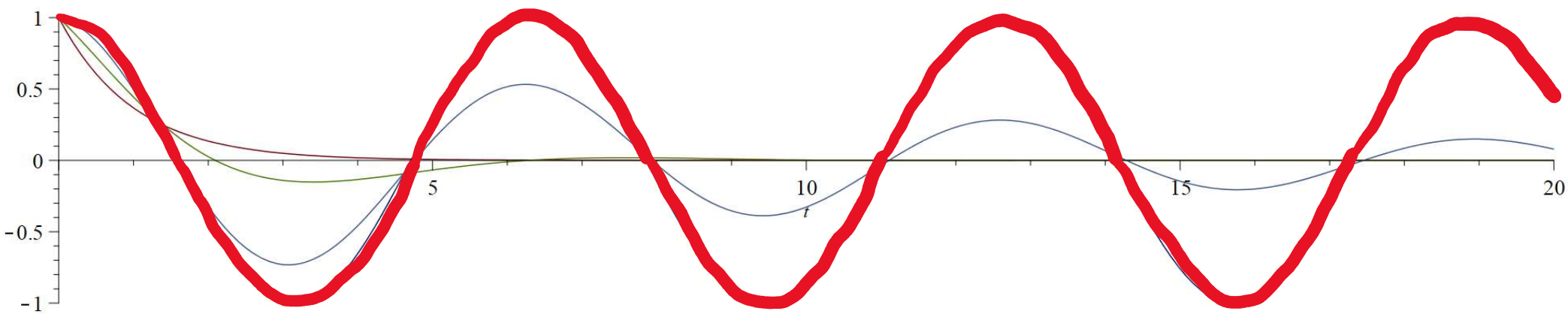

$b = 0$

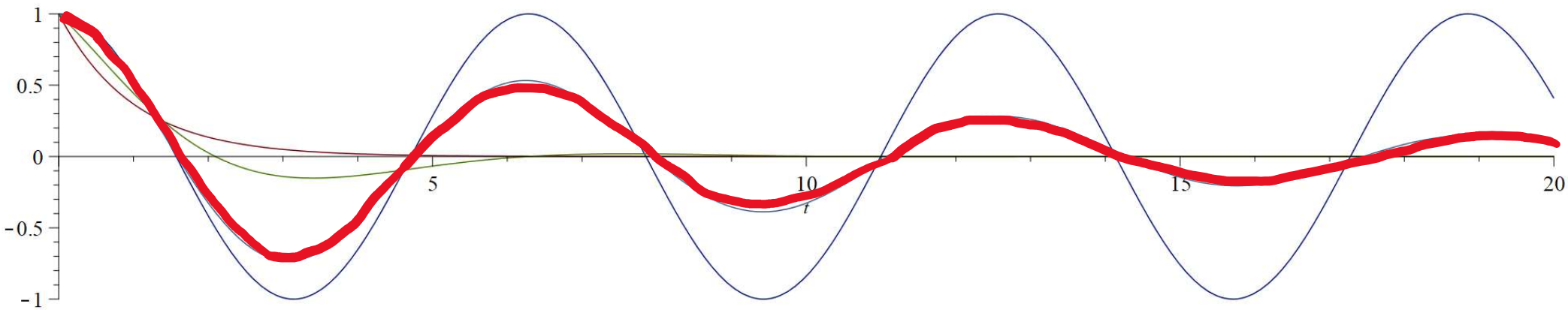

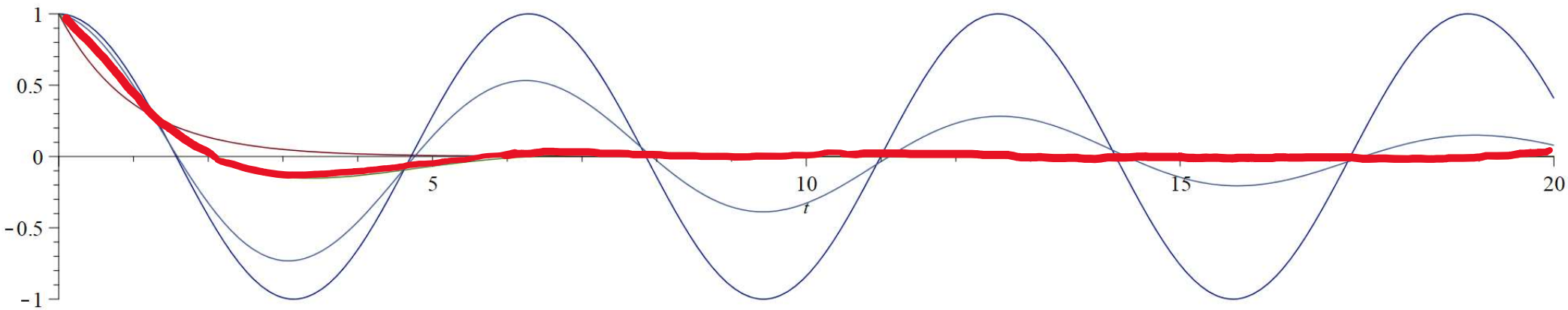

$$b = 0.1 \times 2\sqrt{km}$$

still have $\omega \approx \omega_{b=0} = \sqrt{\frac{k}{m}}$

$b = 0.5 \times 2\sqrt{km}$

Critical damping

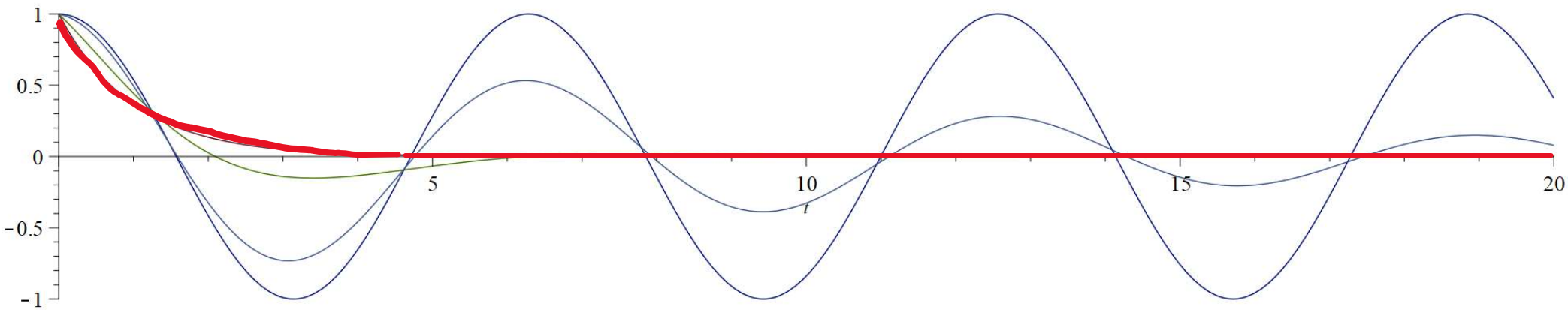

$b = 2\sqrt{km} \Rightarrow \omega = 0$ pure decay, no oscillations

Overdamping: $b > 2\sqrt{km}$

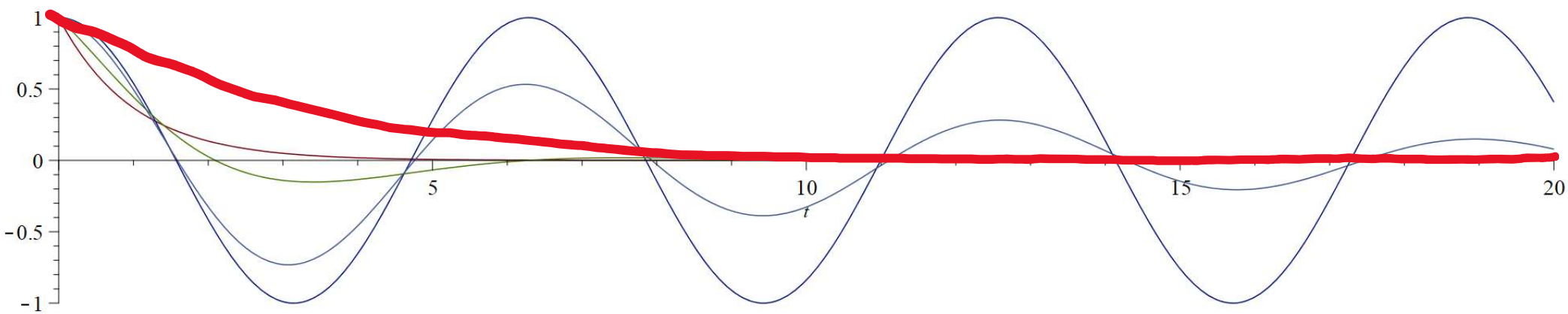

also exponential decay, but slower to reach equilibrium than critical damping

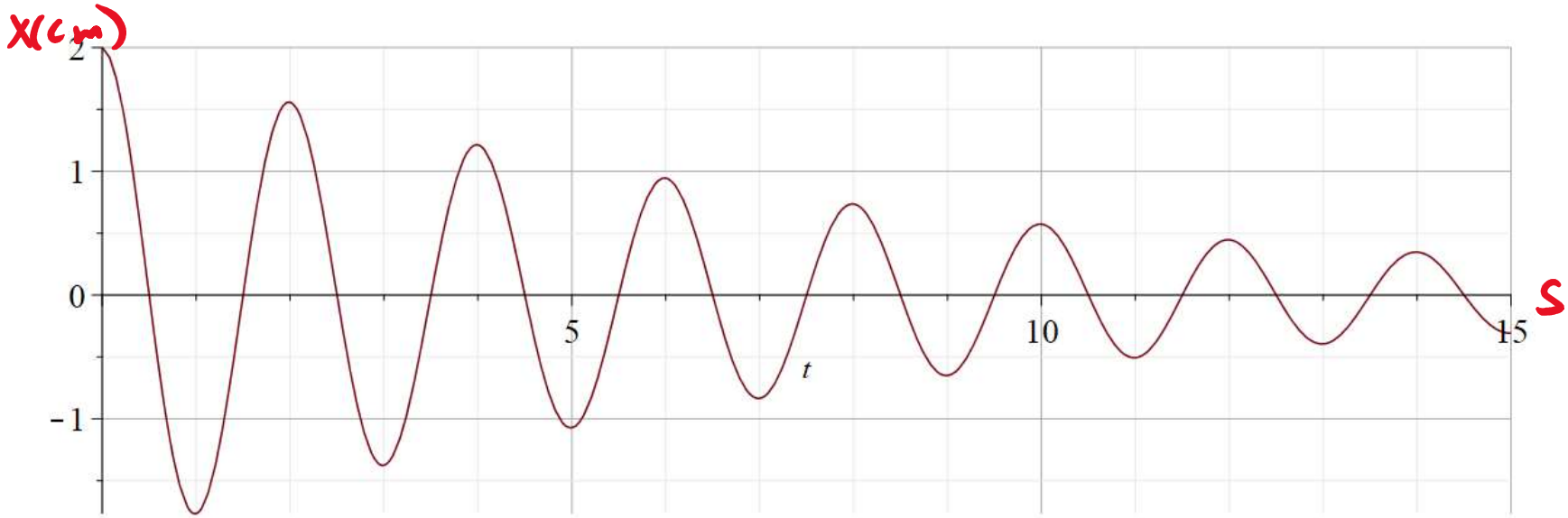

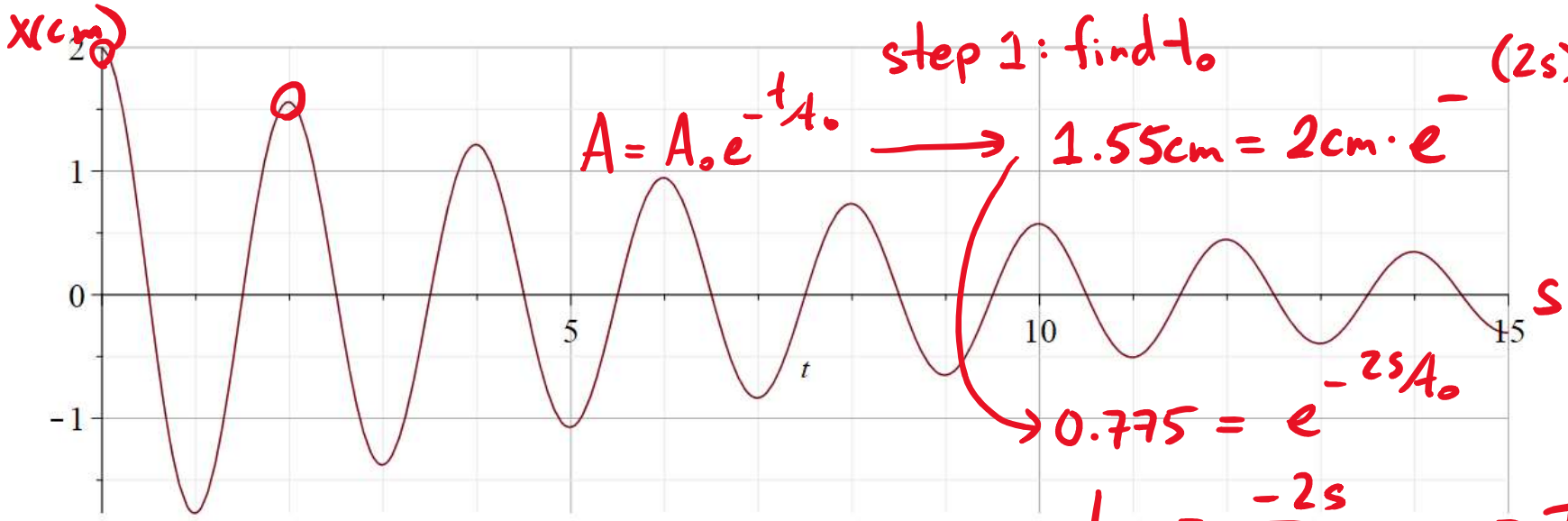

An object with mass 2kg oscillates on a spring with a small amount of damping.

a) What is the damping constant b?

EXTRA: What is the spring constant k?

step 1: find t_0

$A = A_0 e^{-t/t_0} \longrightarrow 1.55\text{cm} = 2\text{cm} \cdot e^{-(2s)/t_0}$

$0.775 = e^{-2s/t_0}$

$t_0 = \frac{-2s}{\ln(0.775)} = 7.85s$

An object with mass 2kg oscillates on a spring with a small amount of damping.

a) What is the damping constant b?

step 2: find b:

$t_0 = \frac{2m}{b} \Rightarrow b = \frac{2m}{t_0} = \frac{4kg}{7.85s}$

$= 0.51 \frac{kg}{s}$

EXTRA: What is the spring constant k?

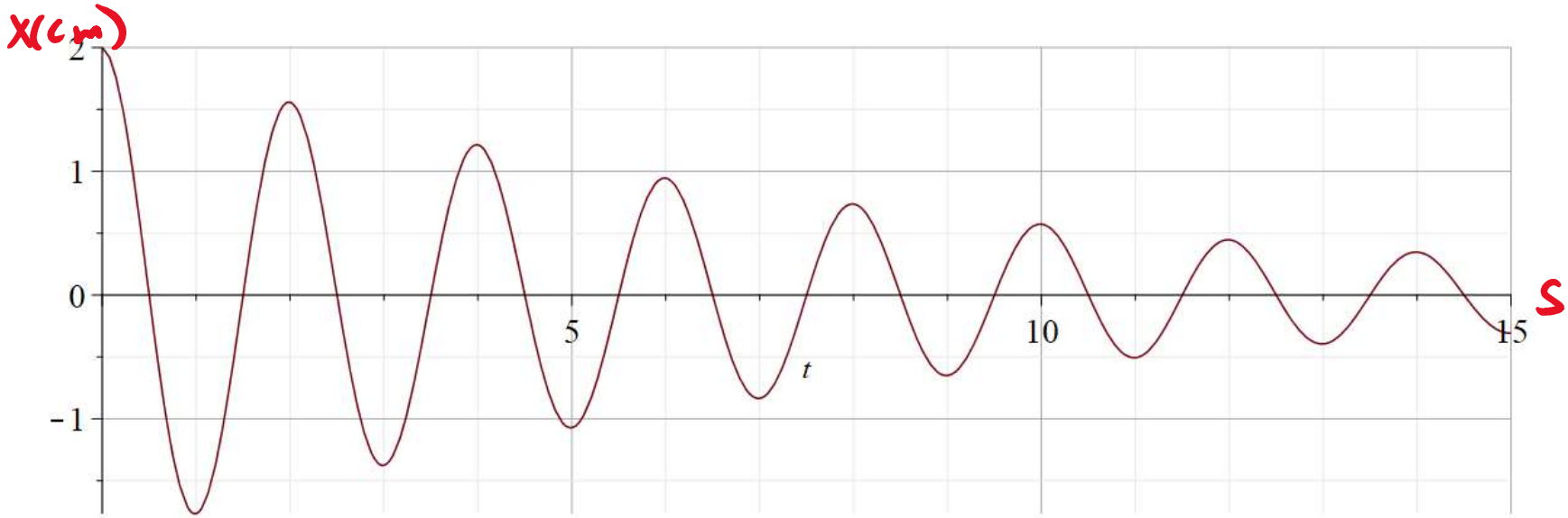

An object with mass 2kg oscillates on a spring with a small amount of damping.

a) What is the damping constant b?

EXTRA: What is the spring constant k?

step 1: find ω $\quad T = 2s$ so $\omega = \frac{2\pi}{T} = 3.1 s^{-1}$

step 2: use $\omega = \sqrt{\frac{k}{m} - \frac{b^2}{4m^2}}$

$\Rightarrow k = m\omega^2 + \frac{b^2}{4m}$

we can ignore these

$= 19.2 \frac{N}{m} + 0.03 \frac{N}{m} \approx 19.2 \frac{N}{m}$

☆ accurate to just use $\omega = \sqrt{\frac{k}{m}}$ unless highly damped.

FORCED OSCILLATIONS:

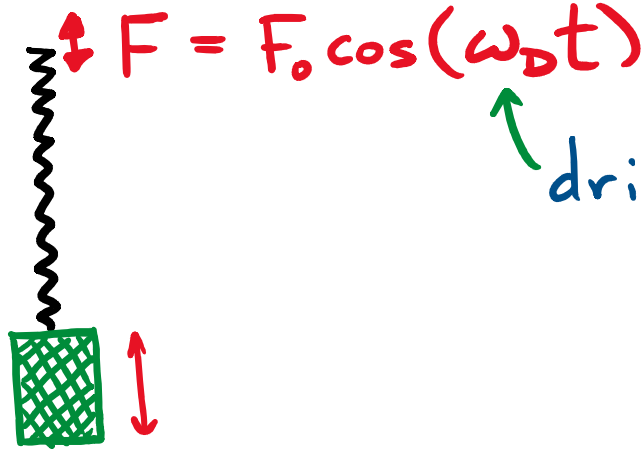

We can add in an oscillating force by hand:

$$F = F_0 \cos(\omega_D t)$$

driving frequency: we choose this

- object will end up oscillating at driving frequency but
  ★ amplitude largest if ω_D matches $\omega_0 = \sqrt{\frac{k}{m}}$

- This is RESONANCE

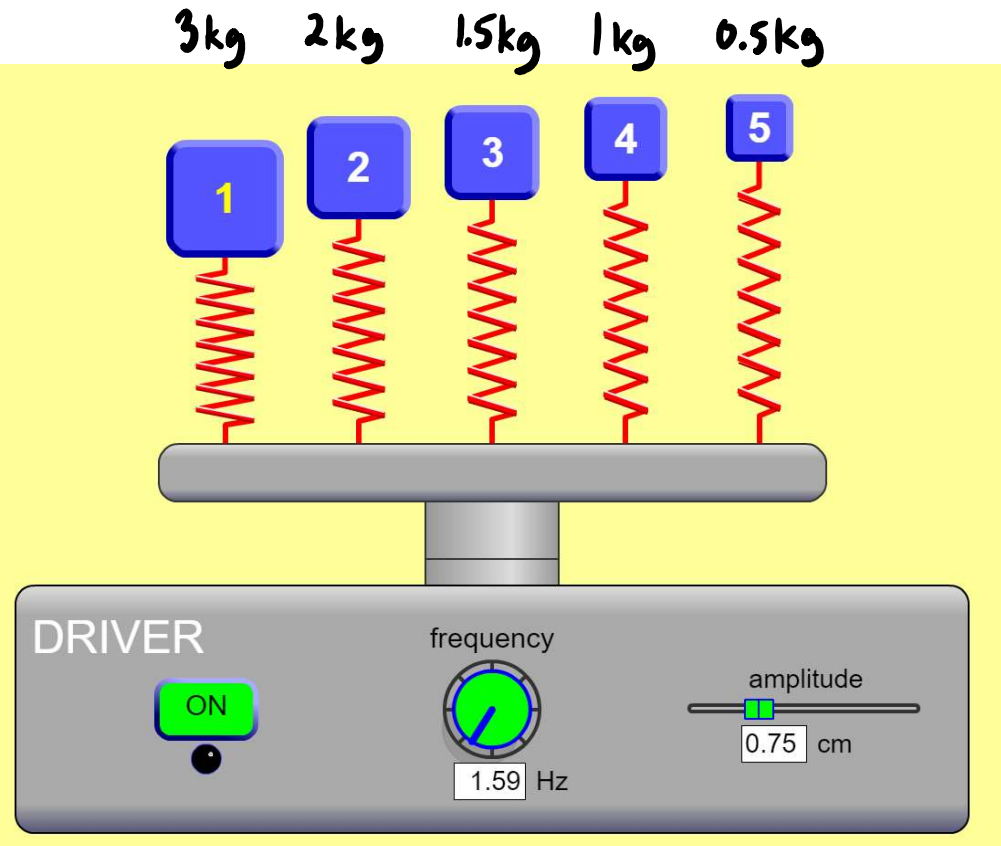

Objects with the masses shown each sit in equilibrium on different springs, all with spring constant 200 N/m and damping constant 1 kg/s. If we turn on a driving force with frequency f = 1.59 s^{-1}, which mass will oscillate with the largest amplitude?

A) 1

B) 2

C) 3

D) 4

E) 5

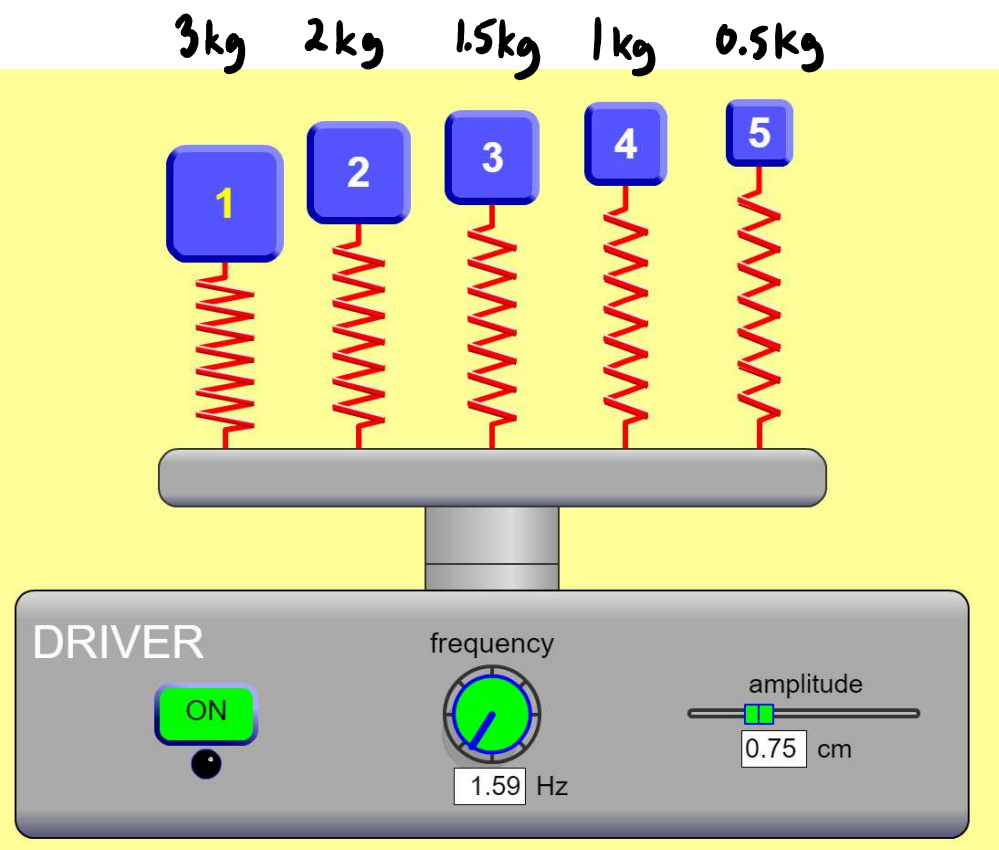

Objects with the masses shown each sit in equilibrium on different springs, all with spring constant 200 N/m and damping constant 1 kg/s. If we turn on a driving force with frequency f = 1.59 s^{-1}, which mass will oscillate with the largest amplitude?

A) 1

B) 2

C) 3

D) 4

E) 5

Have $f_D = 1.59\ s^{-1}$

so $\omega_D = 2\pi f_D \approx 10\ s^{-1}$

Want this to match

$\omega = \sqrt{\frac{k}{m}} = \sqrt{\frac{200\ N/m}{m}}$

so $m = 2$ kg works.